Wat is evenveel 1 – 2 – 3 – 4 – 5 - 6

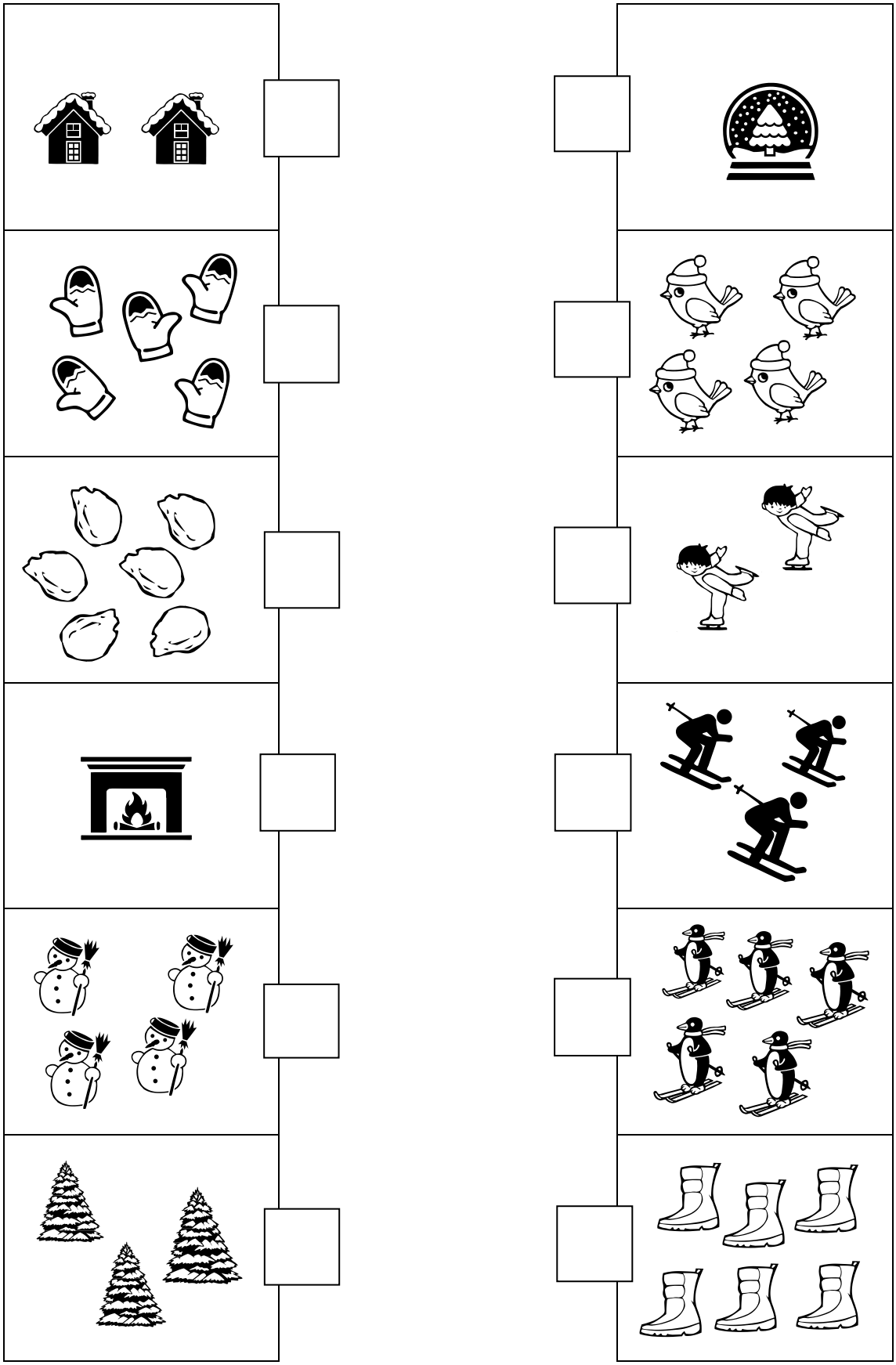

Wat is evenveel 1 - 2 – 3 – 4 – 5 – 6

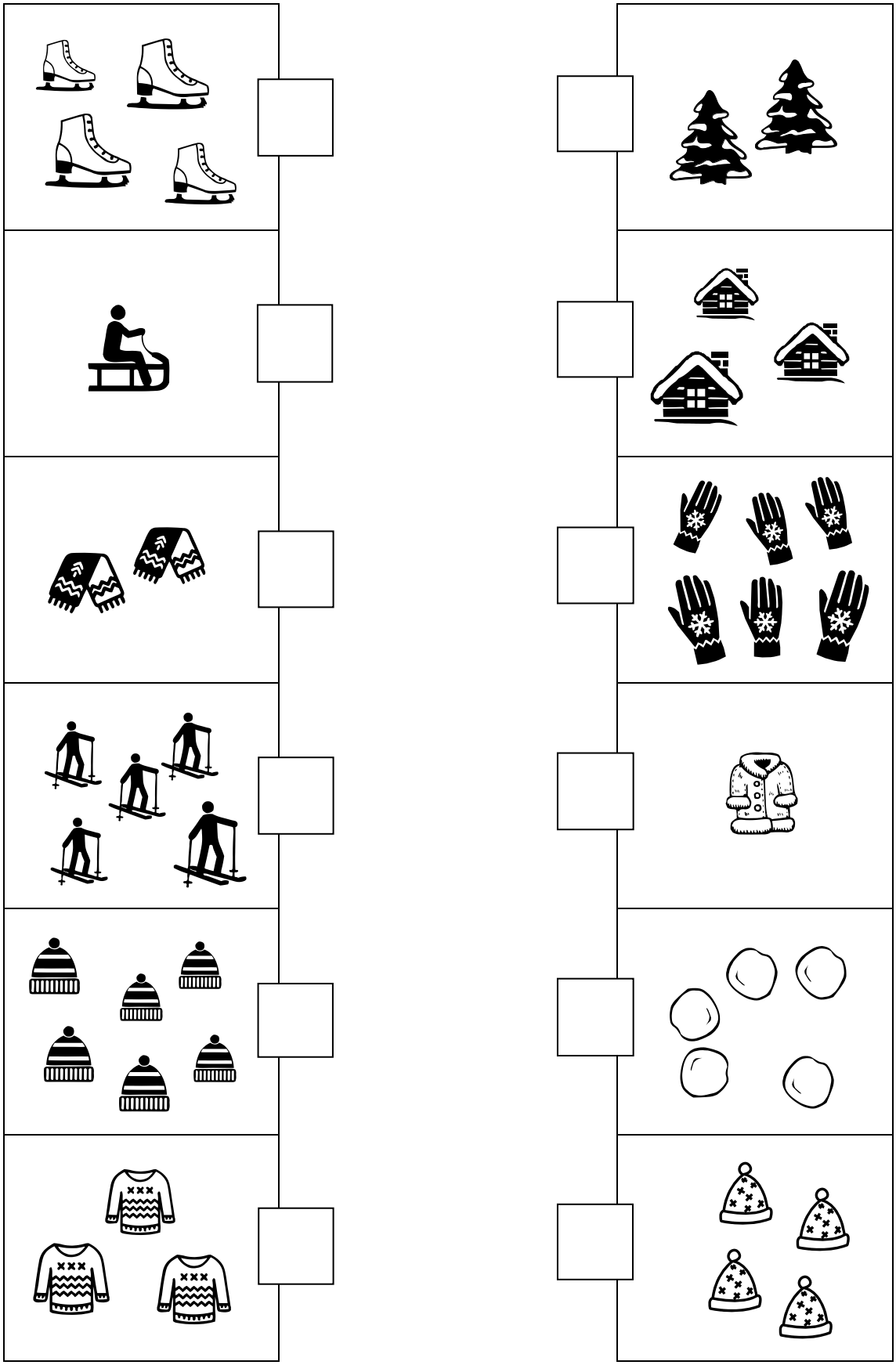