Welk getal hoort bij het plaatje – 1

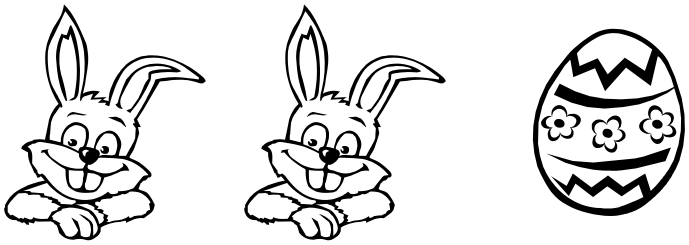

= 5

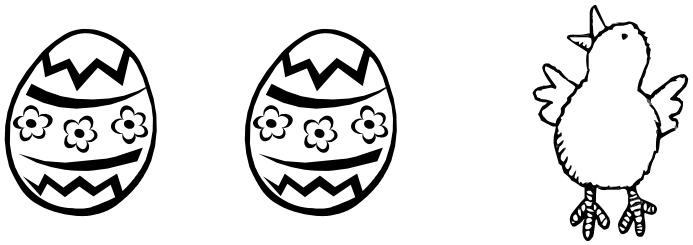

= 5

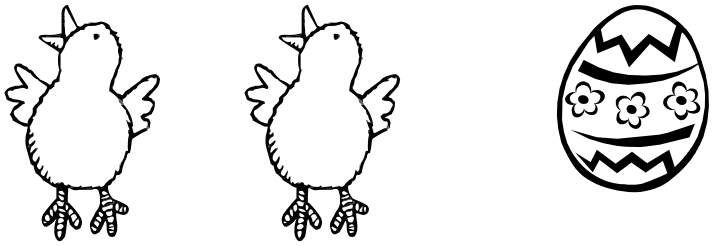

= 7

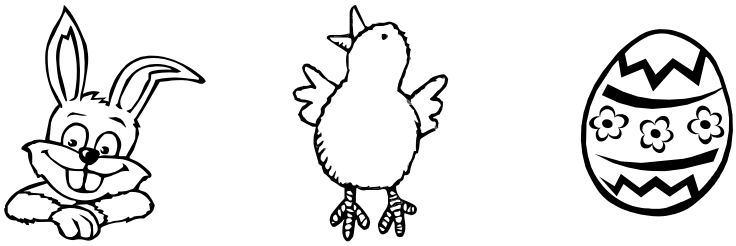

= 6

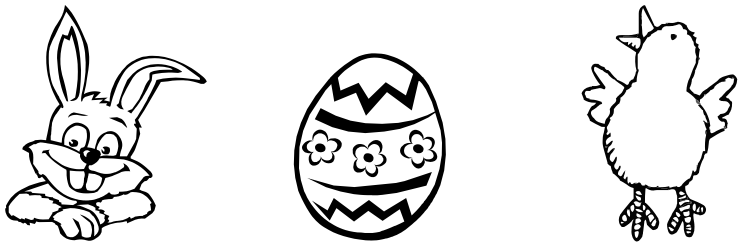

Welk getal hoort hoort bij het plaatje – 2

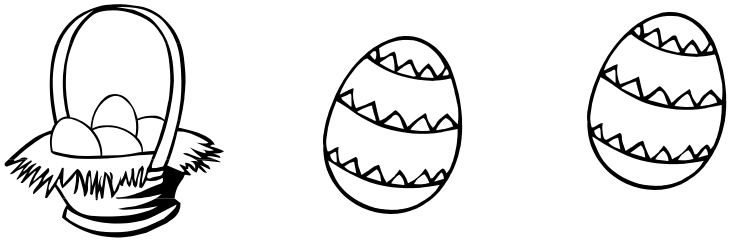

= 8

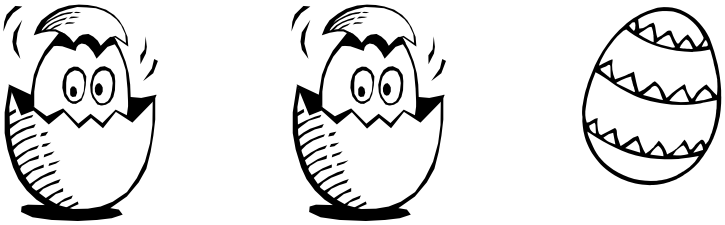

= 8

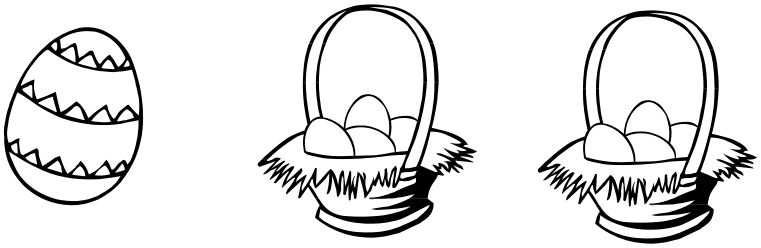

= 10

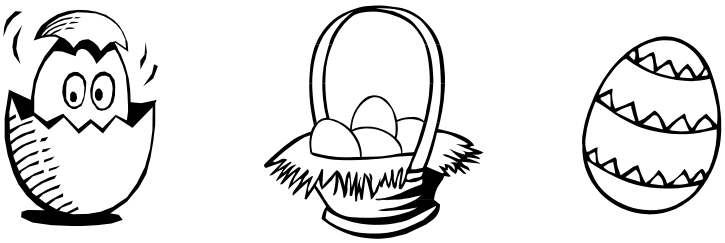

= 9

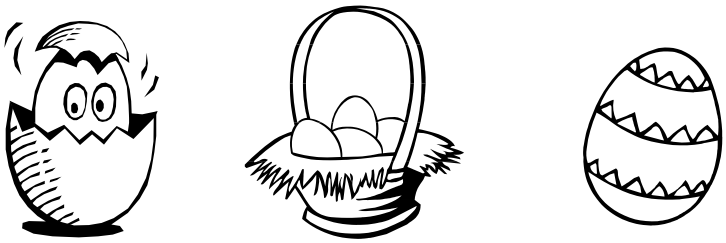

Welk getal hoort hoort bij het plaatje – 3

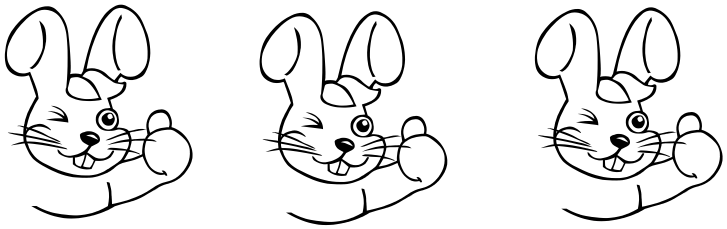

= 9

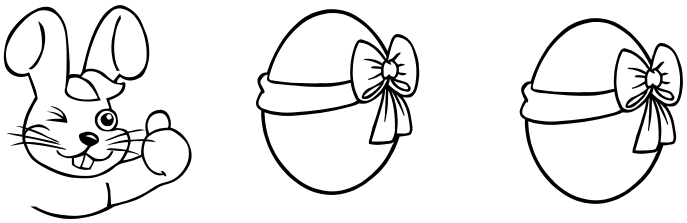

= 5

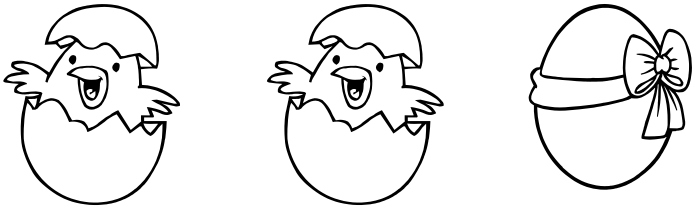

= 9

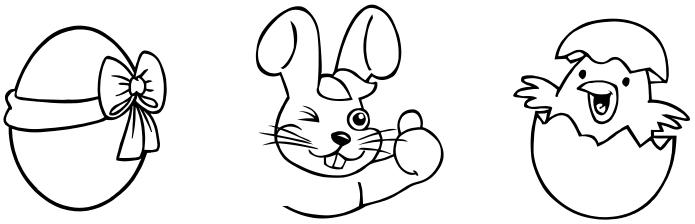

= 8

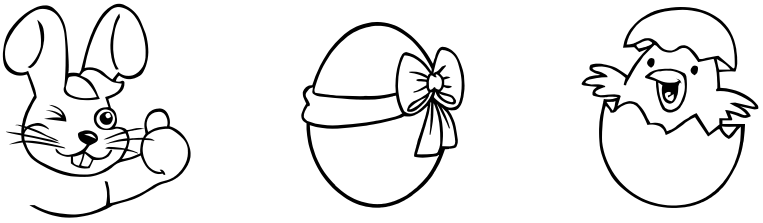

Welk getal hoort hoort bij het plaatje – 4

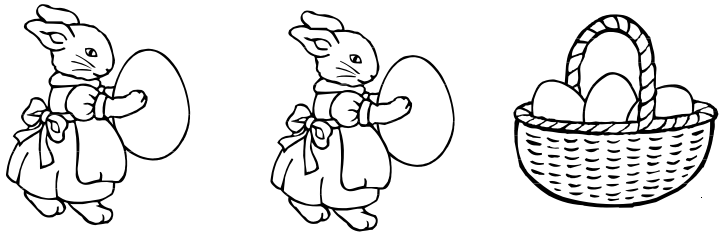

= 10

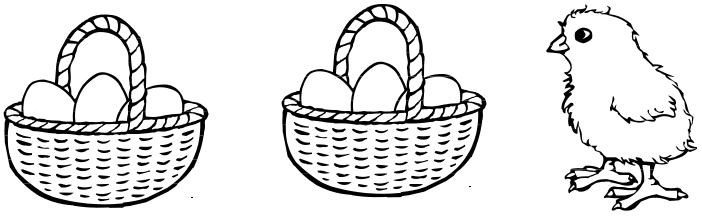

= 10

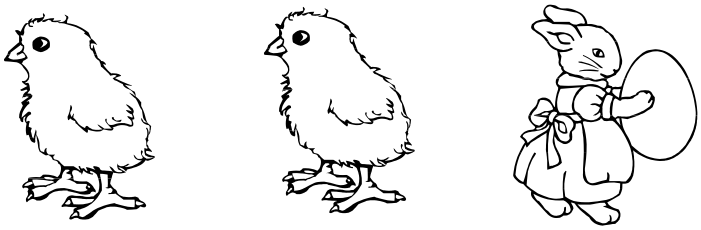

= 7

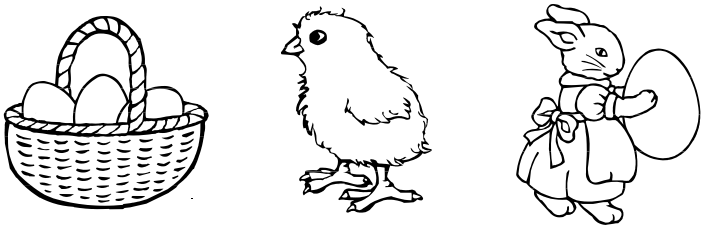

= 9

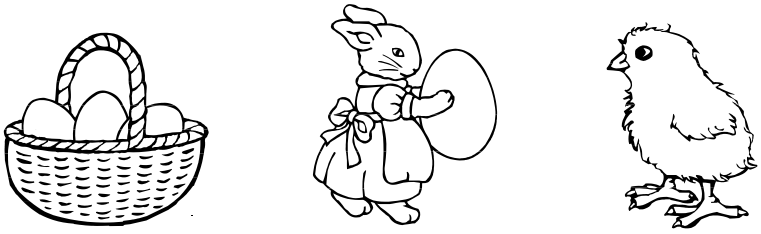